Time Tales

To know the number of minutes in an hour and the number of hours in a day.

Charlie has estimated how long each of these activities will take him. Circle 'yes' or 'no' to show whether you think it is a good estimation. If you circle no, estimate how long you think it will take.

Activity	Charlie's Estimation	Is It Accurate?	Your Estimation
eat breakfast 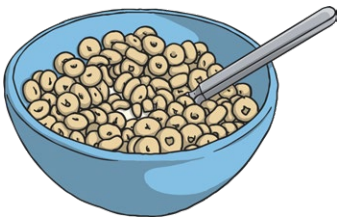	30 seconds	yes or no	
get washed and dressed 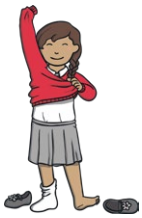	half an hour	yes or no	
maths lesson 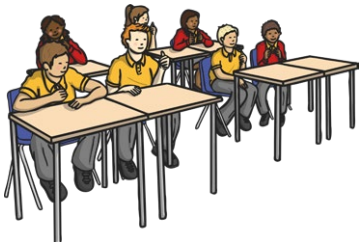	60 seconds	yes or no	
brush your teeth 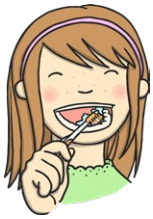	2 hours	yes or no	